qr code math: metric mass matching

Answer Key

Name _____ Date _____

Directions: Draw a line to match each object with its mass. Scan the QR codes to check your work.

object	mass	check
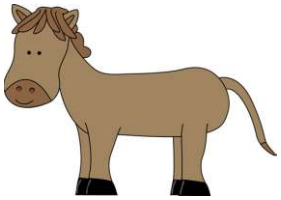	3 grams	
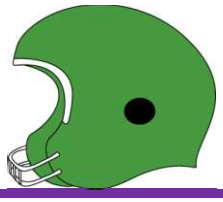	48 kilograms	
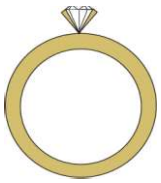	450 kilograms	
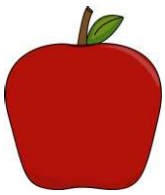	1,200 kilograms	
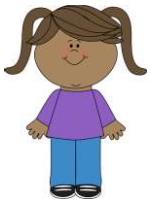	2 kilograms	
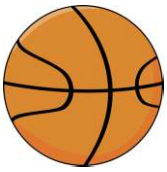	600 grams	
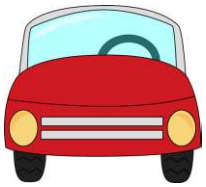	89 grams	

© Amber Harris 2013